St Thomas à Becket Church of England Federation

Blackboys CE Primary School
School Lane
Blackboys
Uckfield
East Sussex
TN22 5LL

Headteacher: Mr G

Framfield CE Primary School
The Street
Framfield
Uckfield
East Sussex
TN22 5NR

Headteacher: Mrs L Pestell

Tuesday 21st July
Maths

Today we are comparing durations of time.

Watch this video first:
https://vimeo.com/436535718

Now work through these questions (there are quite a few questions, so only do as much as you can).

Compare durations of time

1 Write <, > or = to compare the durations of time.

a) 50 minutes ◯ 1 hour

b) quarter of an hour ◯ 15 minutes

c) half an hour ◯ 25 minutes

2 Write the times in order from shortest to longest.

90 minutes	one hour	45 minutes

shortest _____

_____

longest _____

3

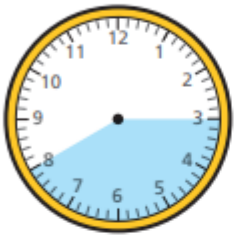

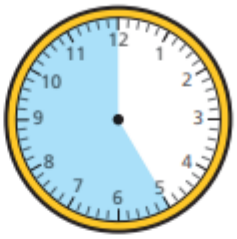

Circle all the durations of time that are longer than half an hour.

35 minutes

three-quarters of an hour

4 Circle all the durations of time that are shorter than half an hour.

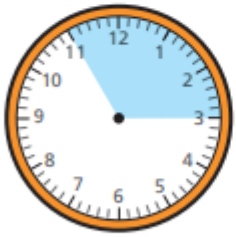

25 minutes

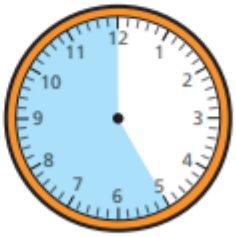

three-quarters of an hour

© White Rose Maths 2020

5 The clocks show the times that Ron and Teddy started and finished tidying their rooms.

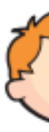

Ron

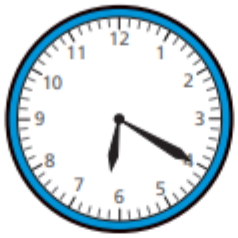

started

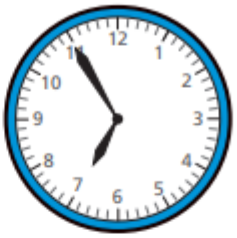

finished

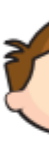

Teddy

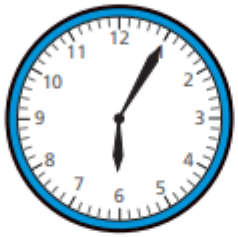

started

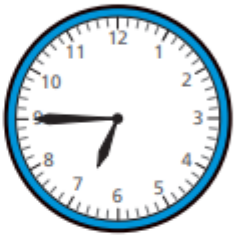

finished

Who tidied their room in the shortest amount of time? _____

How did you work this out?

6

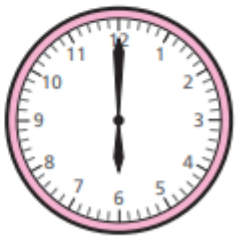

Aisha and Kim both started their homework at 6 o'clock.

Aisha finished her homework at 25 past 6

Kim's homework took her 10 minutes longer.

What time did Kim finish her homework?

_____

7 The children in Class 2 ran around the edge of the school field.

The table shows their start and finish times.

Name	Start time	Finish time
Tommy	10 past 2	half past 2
Amir	quarter past 2	half past 2
Dora	20 past 2	quarter to 3
Rosie	20 past 2	20 to 3

Use the information in the table to complete the sentences.

a) _____ took the longest time.

b) _____ took the shortest time.

c) Tommy ran faster than _____.

d)

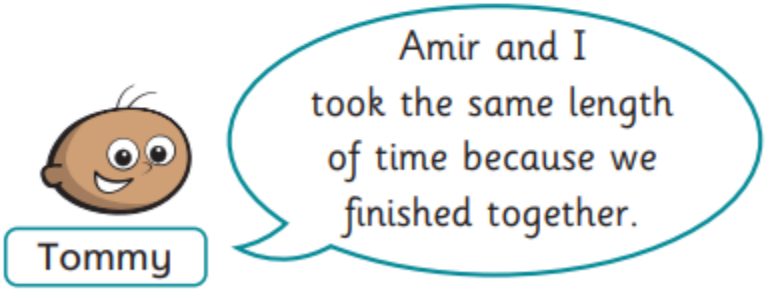

Is Tommy correct? _____

How do you know?

© White Rose Maths 2020